Geo.4 Family Support Material

Main ideas in this unit

In this unit, your student will be learning about right triangle trigonometry. Trigonometry is the study of triangle measure. In a previous unit students studied similar triangles, now they can apply what they learned about similar triangles to right triangles in this unit. Right triangles turn out to be useful enough that there is a whole unit of study on them.

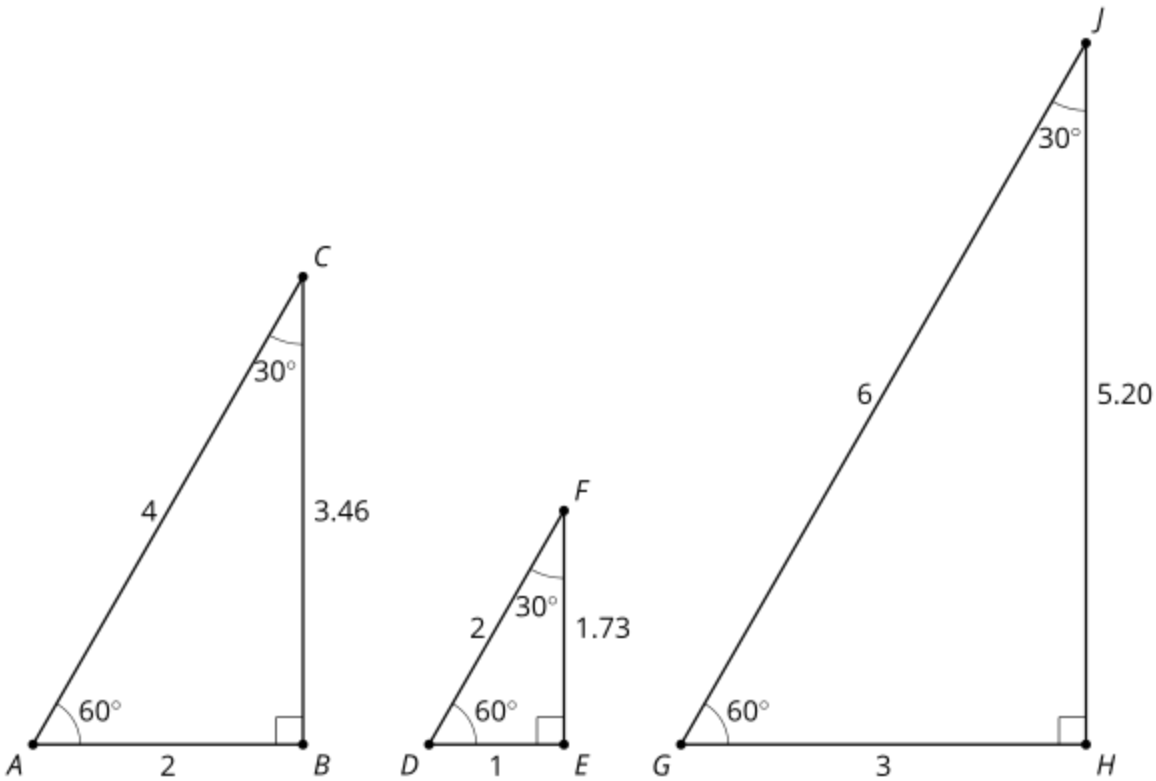

What do you notice about these triangles? What do you wonder about them?

You may notice that the hypotenuse (the longest side) is always twice as long as the shortest side. This ratio of $1 : 2$ for $\text{short} : \text{hypotenuse}$ applies to any triangle with angles measuring $30^\circ, 60^\circ$, and 90°. That's because all of these triangles are similar triangles, and corresponding sides are proportional in similar triangles. The shortest side is opposite the 30 degree angle, so we call this ratio $\sin(30) = \frac{1}{2}$. We say the sine of a 30 degree angle is equal to $\frac{1}{2}$. The definition of sine is the ratio of the opposite side to the hypotenuse in a right triangle.

Mathematicians recorded the ratios for right triangles with a variety of acute angles in tables. Then as calculators became more powerful the information in the table was programmed into scientific calculators. So instead of having to draw and measure the sides of a triangle, we can look up the ratio for any right triangle. This allows us to make calculations about triangle measures without making precise diagrams.

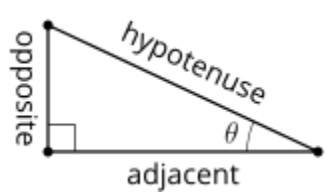

In this unit students learn the names of 3 trigonometric ratios. θ is a Greek letter used to represent an angle measure, such as 30 degrees in the previous example.

$\sin(\theta) = \frac{\text{opposite}}{\text{hypotenuse}}$

$\cos(\theta) = \frac{\text{adjacent}}{\text{hypotenuse}}$

$\tan(\theta) = \frac{\text{opposite}}{\text{adjacent}}$

Here is a task to try with your student:

angle **adjacent leg ÷ hypotenuse** **opposite leg ÷ hypotenuse** **opposite leg ÷ adjacent leg**

30°	0.866	0.500	0.577
40°	0.766	0.643	0.839
50°	0.643	0.766	1.192
60°	0.500	0.866	1.732

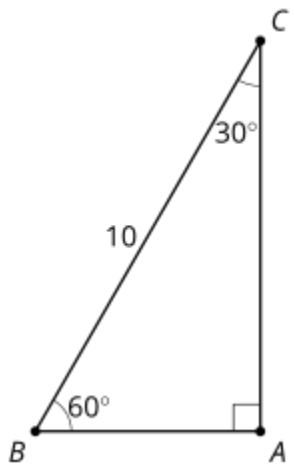

1. How long is side AB? Show or explain your reasoning.
2. How long is side AC? Show or explain your reasoning.
3. How long is side DE? Show or explain your reasoning.
4. How long is side FD? Show or explain your reasoning.

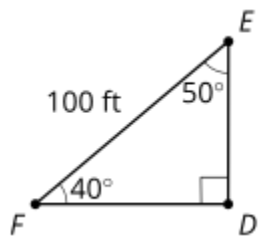

Solution

1. $\mathrm{AB} = 5$ inches. It's half of 10 inches. $\sin(30) = \frac{\mathrm{AB}}{10}$ so $0.5 = \frac{\mathrm{AB}}{10}$
2. $\mathrm{AC} = \sqrt{75}$ or about 8.66 inches. $5^2 + (\mathrm{AC})^2 = 10^2$ so $0.866 = \frac{\mathrm{AC}}{10}$
3. $\mathrm{DE} = 64.3$ feet. $\sin(40) = \frac{\mathrm{DE}}{100}$ so $0.643 = \frac{\mathrm{DE}}{100}$
4. $\mathrm{FD} = 76.6$ feet. $6.43^2 + (\mathrm{FD})^2 = 100^2$. $\cos(40) = \frac{\mathrm{FD}}{100}$ so $0.766 = \frac{\mathrm{FD}}{100}$

IM Algebra 1, Geometry, Algebra 2 is copyright 2019 Illustrative Mathematics and licensed under the Creative Commons Attribution 4.0 International License (CC BY 4.0).

The Illustrative Mathematics name and logo are not subject to the Creative Commons license and may not be used without the prior and express written consent of Illustrative Mathematics.